# answers

# Ten Frame

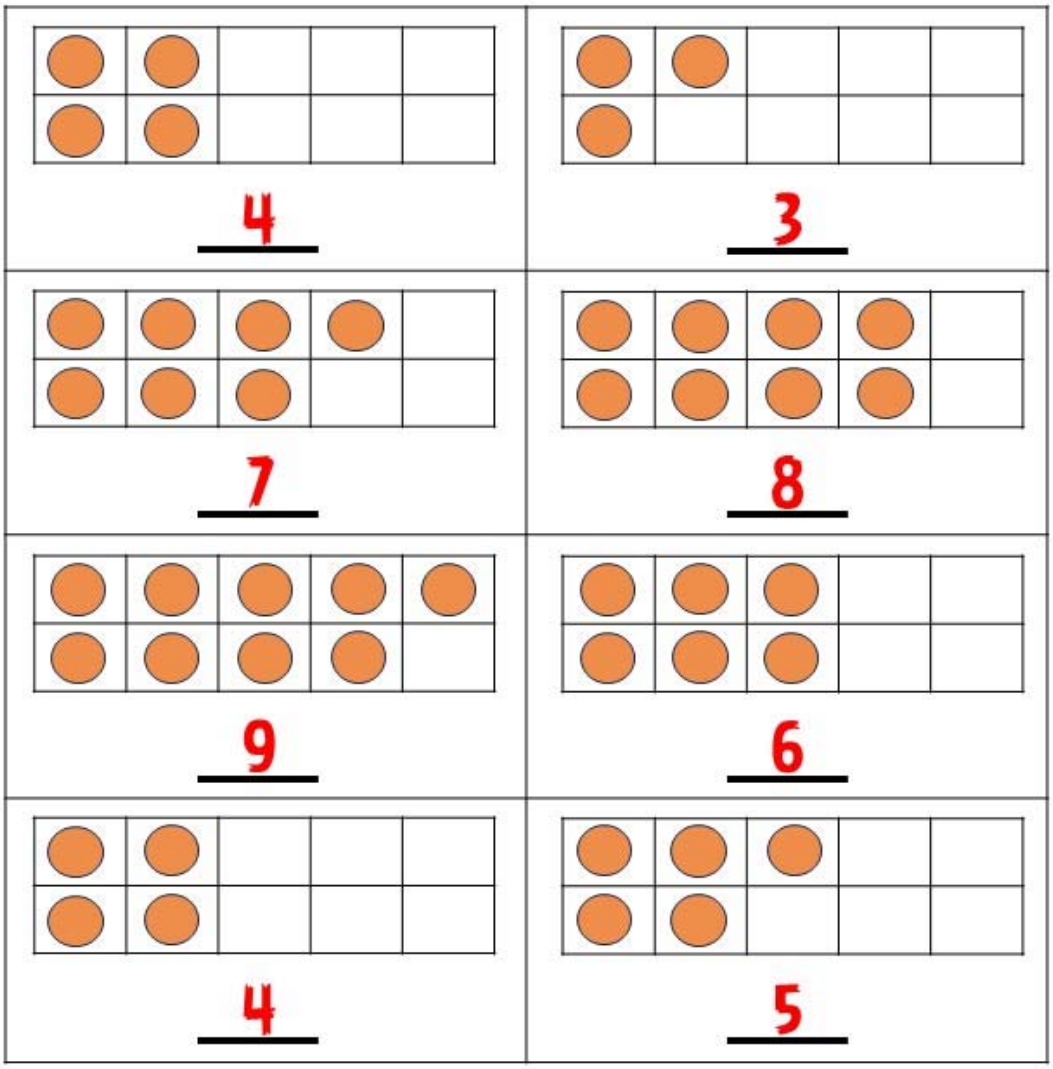

***Instructions*** Look at each box with the ten spaces. Count how many pictures are inside the box and then write the number that corresponds to the number you counted.

objective achieved?

© GetWorksheets.com