answers

Ten Frame

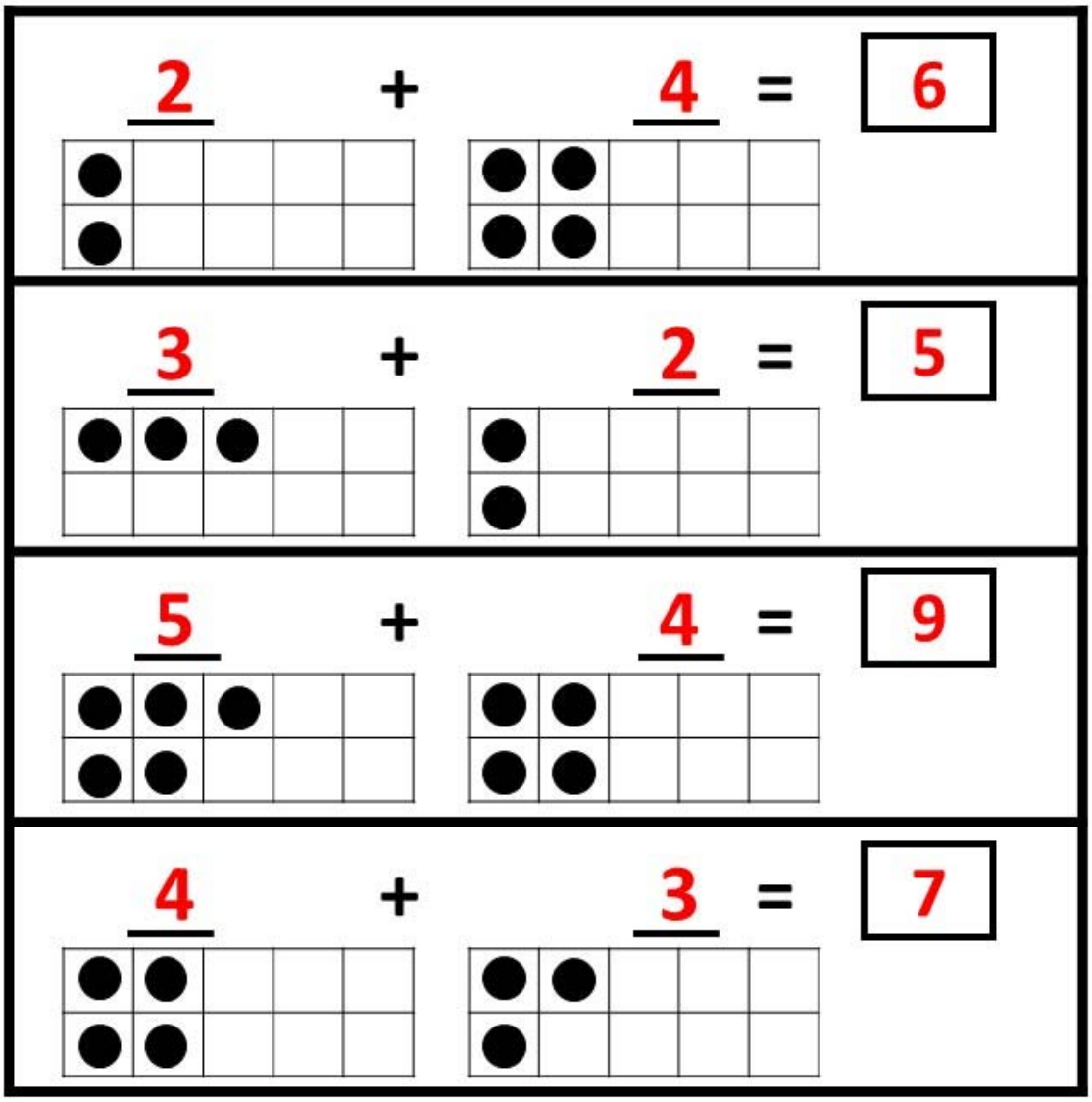

Instructions Count the dots in each ten frame and write the total number to solve the problem.

objective achieved?

© GetWorksheets.com