answers

Ten Frame

Instructions Look at the problem and then fill in the ten boxes to find the answer. Color in the boxes.

A 3 + 6 = **9**	B 2 + 6 = **8**
C 4 + 1 = **5**	D 7 + 2 = **9**
E 4 + 4 = **8**	F 4 + 2 = **6**
G 2 + 3 = **5**	H 3 + 4 = **7**

objective achieved?

© GetWorksheets.com