Name _____

Division on a Number Line

Instructions: "Look at the number line, count how many jumps there are and write the division that represents that pattern."

1.

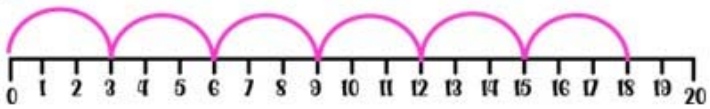

___ ÷ ___ = ___

2.

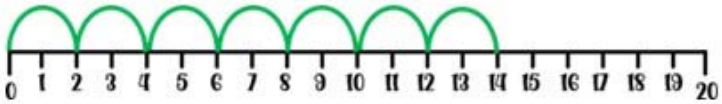

___ ÷ ___ = ___

3.

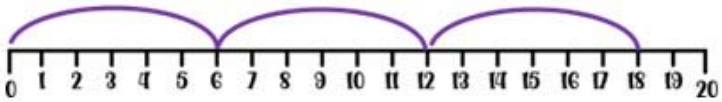

___ ÷ ___ = ___

4.

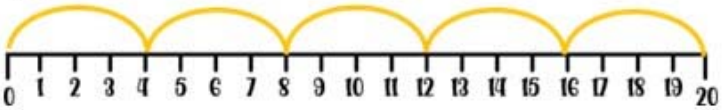

___ ÷ ___ = ___

5.

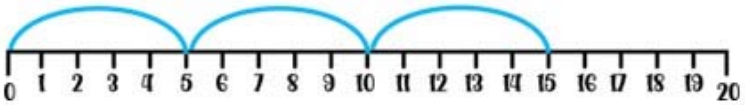

___ ÷ ___ = ___

objective achieved?

© GetWorksheets.com